6202-01 Estimating on a number line (pg 1)

Free resources from Mathsblog in association with www.mathsgogogo.co.uk © Mathsgogogo

1.

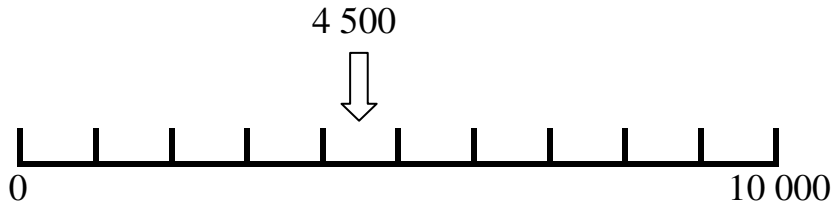

This line shows the numbers up to 10 000 divided into thousands. Draw an arrow to show the following numbers (the first has been done for you).

5 000, 7 500, 3 200, 1 000, 9 900

2.

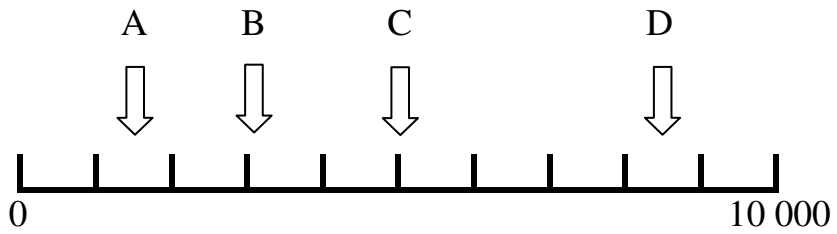

Where are the arrows pointing on this line?

3.

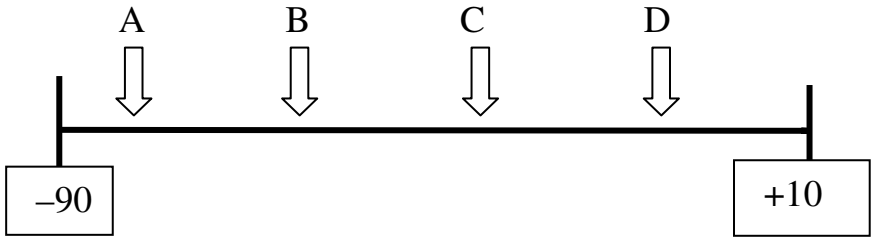

Where are the arrows pointing on this line?

4.

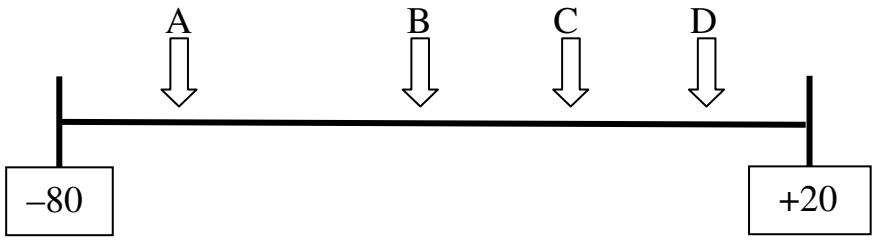

Where are the arrows pointing on this line?

6202-01 Estimating on a number line (pg 1) Answers

Free resources from Mathsblog in association with www.mathsgogogo.co.uk © Mathsgogogo

2. A 1 500 B 3 100 C 5 000 D 8 500

3. A –80 B –58 C –34 D –10

4. A –63 B –32 C –12 D 6