Free resources from Mathsblog in association with www.mathsgogogo.co.uk © Mathsgogogo

How many dots? Write the numbers underneath these:

1.

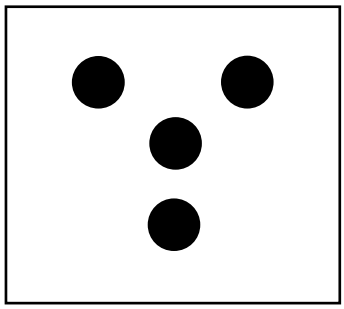

_____

2.

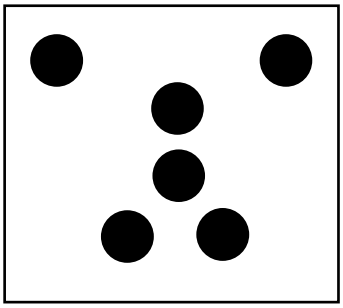

_____

3.

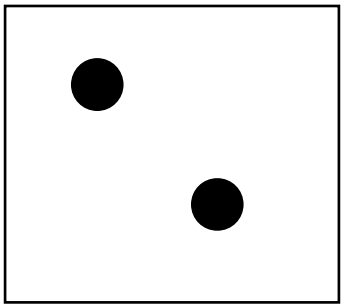

_____

4.

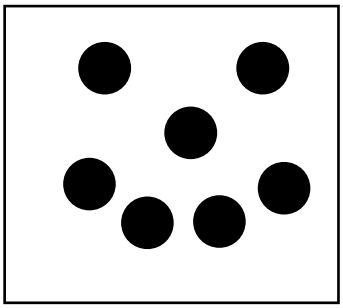

_____

5.

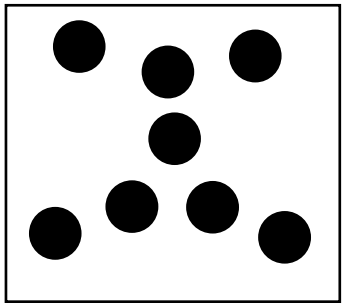

_____

6.

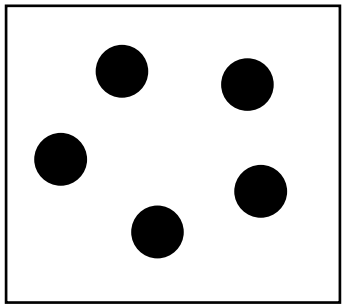

_____

0

1

2

3

4

5

6

7

8

9