How long did each journey take?

1.

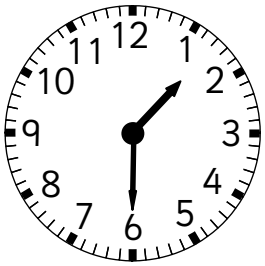

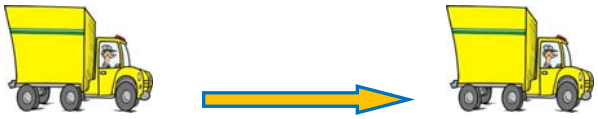

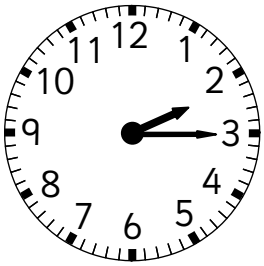

minutes

2.

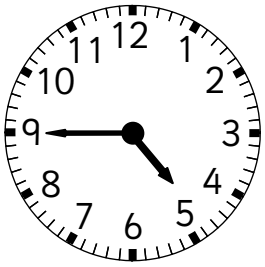

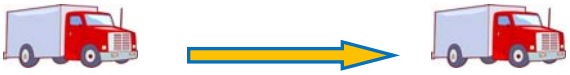

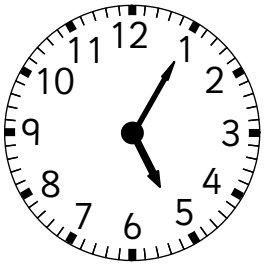

minutes

3.

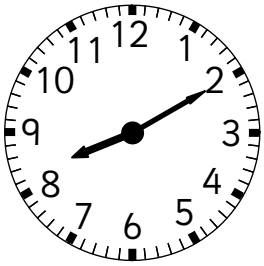

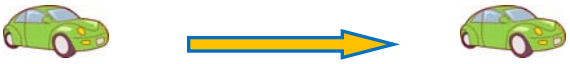

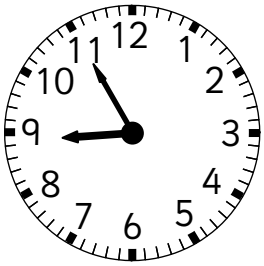

minutes

4.

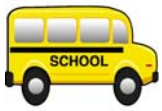

7:25

minutes

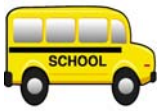

8:20

5.

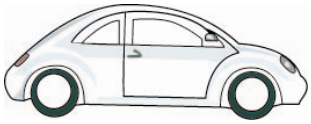

5:35

minutes

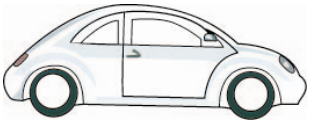

6:10

Answers

1. 45 min
2. 20 min
3. 45 min
4. 55 min
5. 35 min

Lots more like this on the MathSphere, 'It's All Figured Out' worksheet CD www.mathsphere.co.uk