Train tickets (2)

Maths worksheets from mathsblog.co.uk

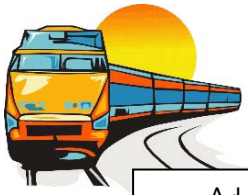

Train tickets from London to Eastbourne

	Single	Return
Adult	£15	£25
Child	£8	£12

1. How much does it cost for two adults to buy single tickets? £
2. How much change from £20 would I get if I bought one child return ticket. £
3. How much would three child single tickets cost? £
4. How many adult return tickets could I buy for £60 ?
5. How much does it cost for one adult and two children to buy single tickets? £
6. How much change from £40 would I get if I bought two return child tickets? £
7. A family of two adults and one child bought return tickets. How much did it cost them? £
8. How much more is a child return ticket than a single ticket? £

Train tickets (2)

Maths worksheets from mathsblog.co.uk

Answers

Page 1

1. £30 2. £8 3. £24 4. 2

5. £31 6. £16 7. £62 8. £4