Ordering amounts of money

Maths worksheets from mathsblog.co.uk

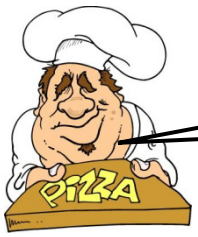

Put these amounts in order, starting with the **smallest**.

1.

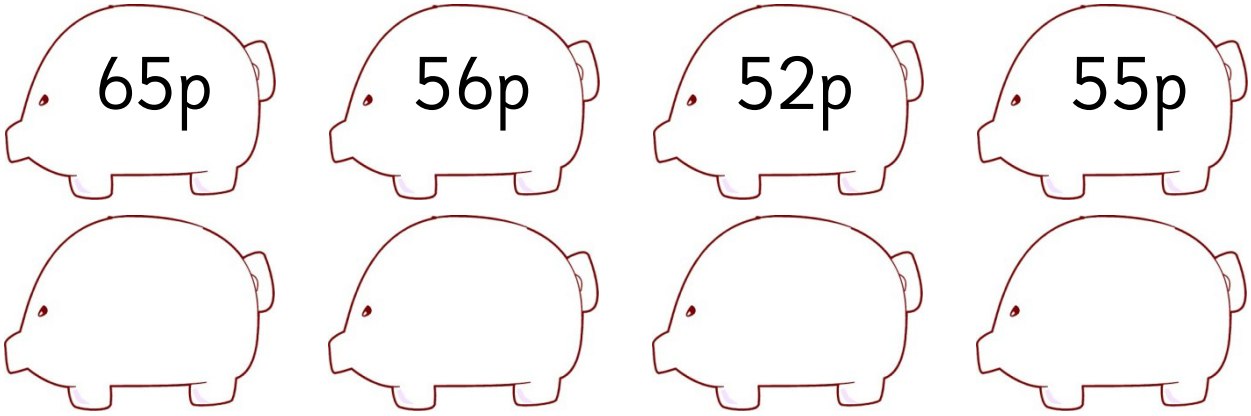

2.

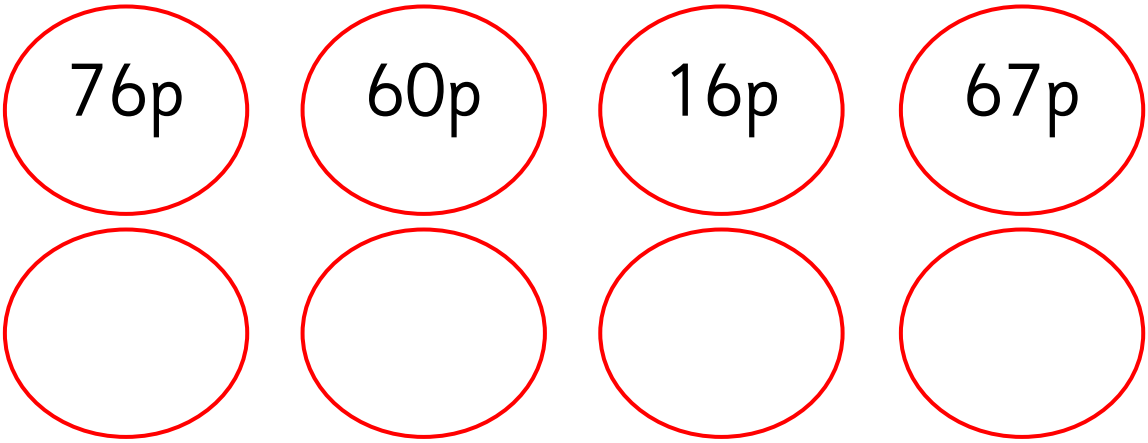

3.

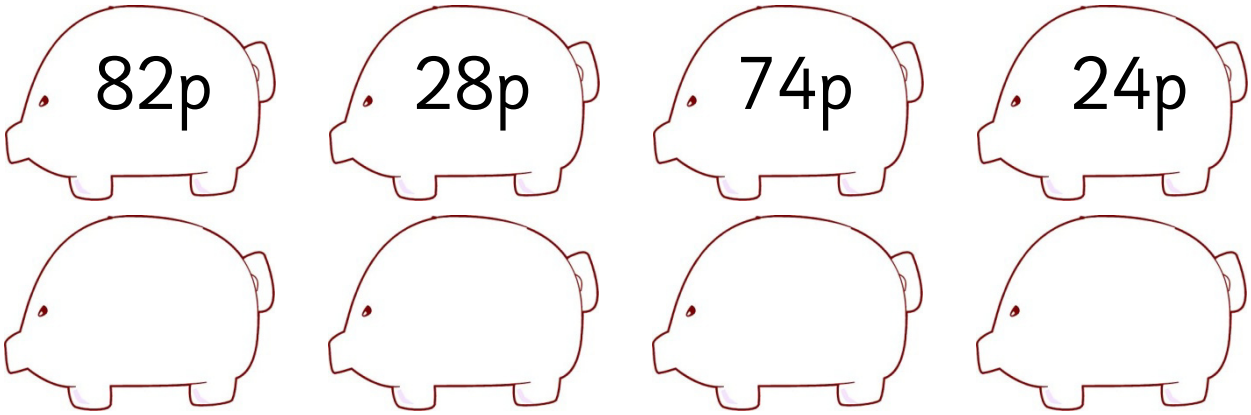

Answers

Page 1

1. 52p 55p 56p 65p
2. 16p 60p 67p 76p
3. 24p 28p 74p 82p